Subtract within 10

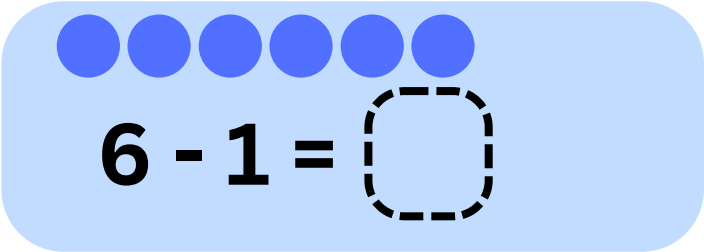

Instruction: Solve each subtraction. Write the answer in the box.

6 - 1 = ☐

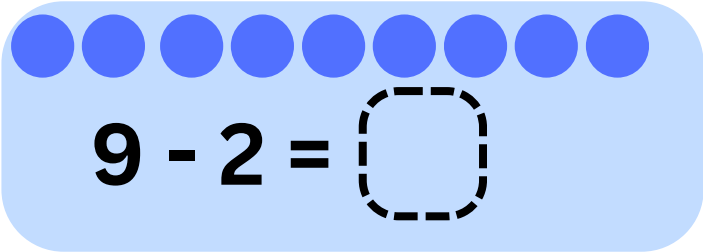

9 - 2 = ☐

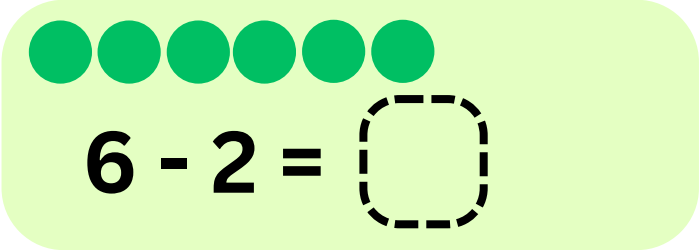

6 - 2 = ☐

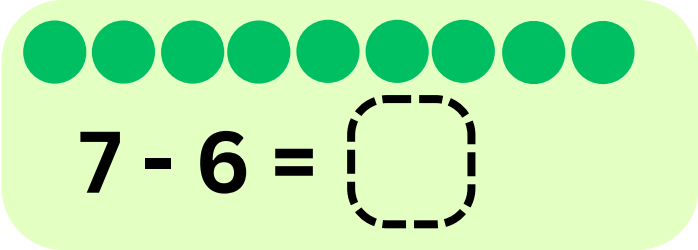

7 - 6 = ☐

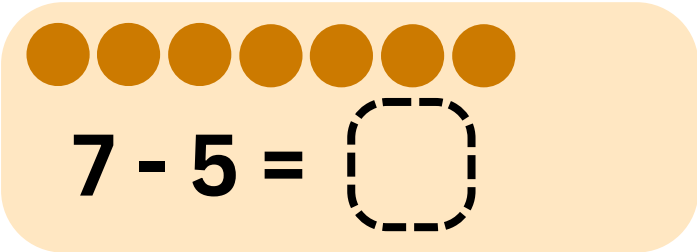

7 - 5 = ☐

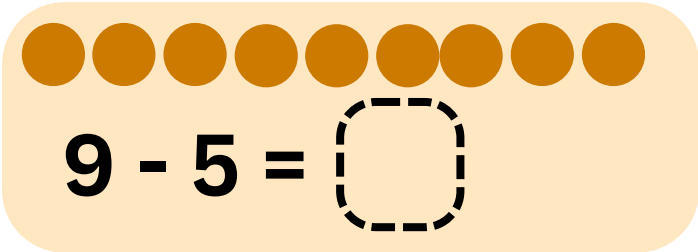

9 - 5 = ☐

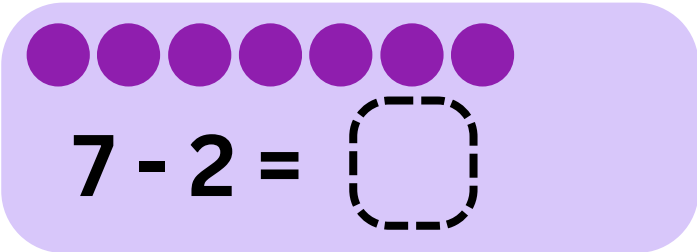

7 - 2 = ☐

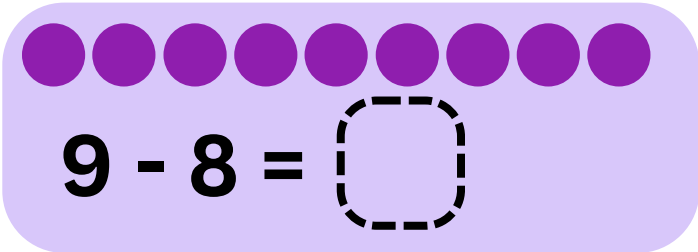

9 - 8 = ☐

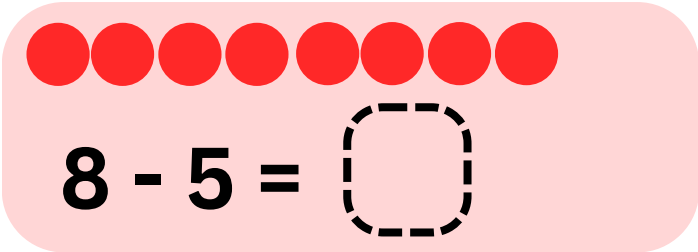

8 - 5 = ☐

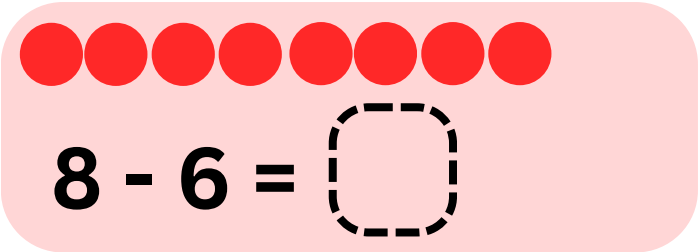

8 - 6 = ☐

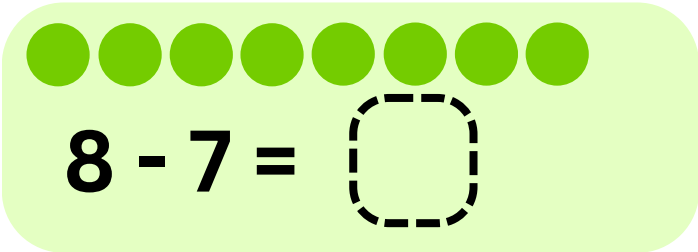

8 - 7 = ☐

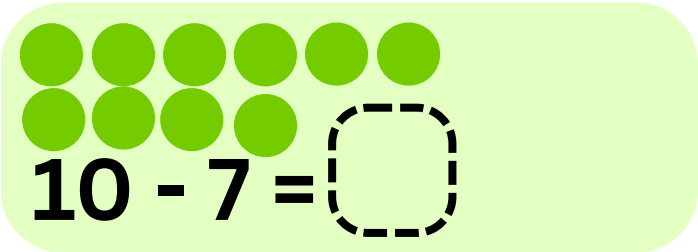

10 - 7 = ☐