Free Education Hub

Student Name: _____ Obtain Marks: _____

Subtract within 10

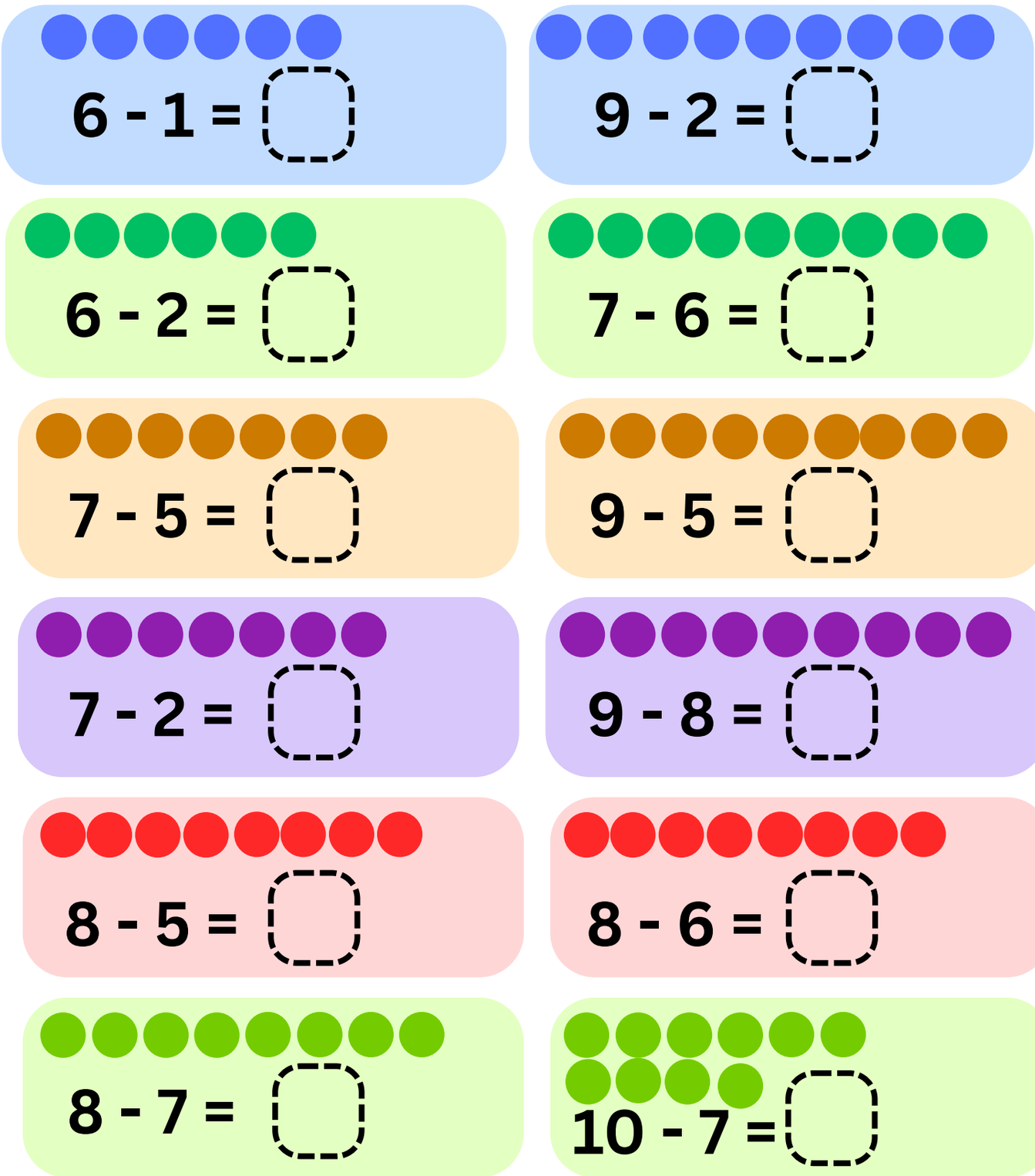

Instruction: Solve each subtraction. Write the answer in the box.