Student Name: _____ Obtain Marks: _____

Name the Shape

Instruction: Look at each Shape. Circle the correct name.

Square Circle Triangle

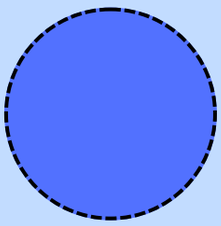

Square Circle Triangle

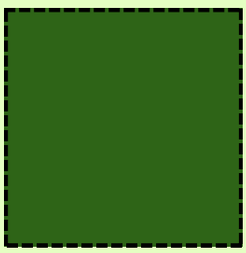

Triangle Circle Oval

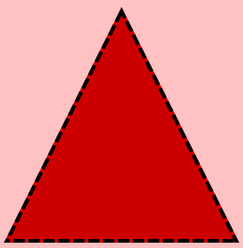

Square Triangle Rectangle

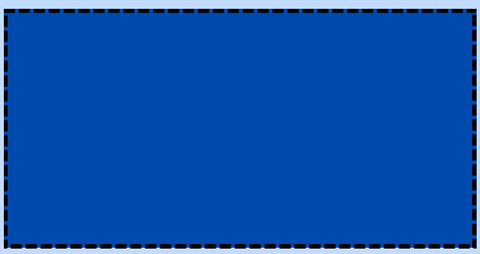

Circle Oval Diamond

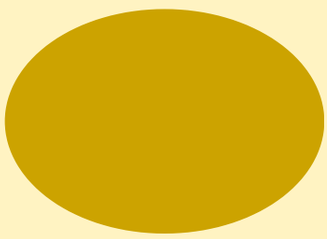

Star Diamond Rectangle

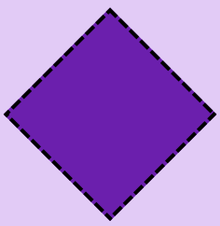