Free Education Hub

Student Name: _____ Obtain Marks: _____

Count and circle the answer.

4 6

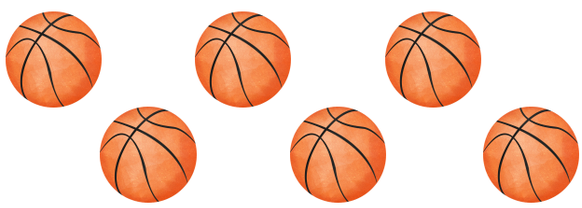

3 8

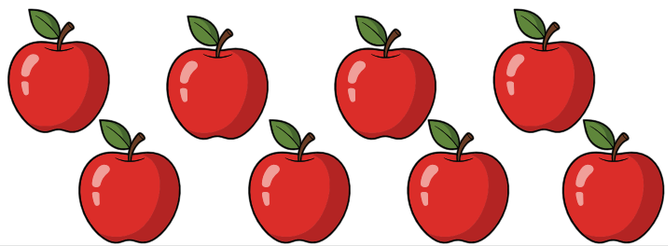

5 4

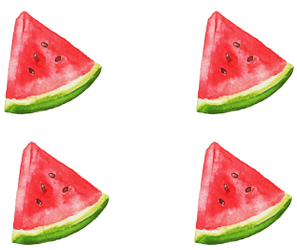

2 5

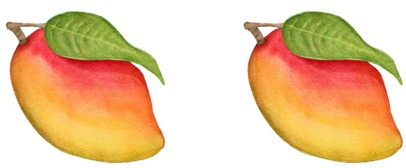

1 3

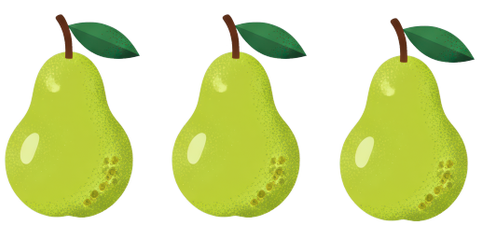

5 6

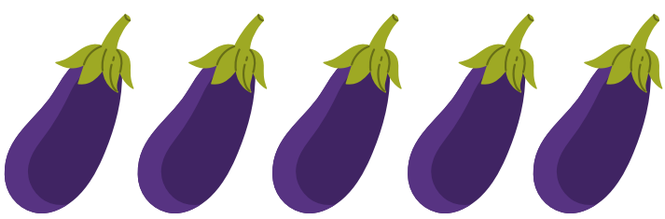

9 7

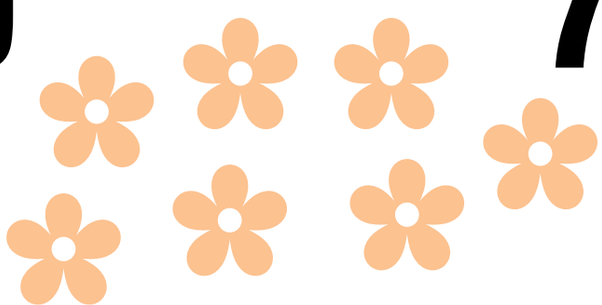

9 8

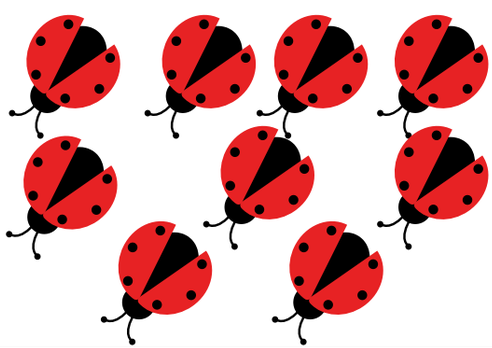